Andy's Christmas Costume Maths Challenge

Help Andy work out which costume represents which number and put the solutions in the boxes below

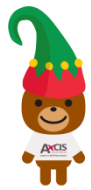	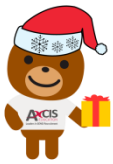	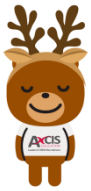	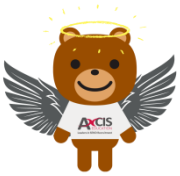	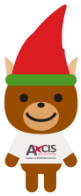
=	=	=	=	=

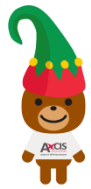	+	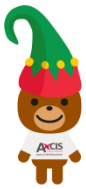	=	2
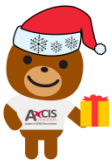	+	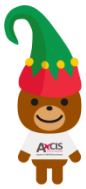	=	5
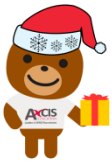	-	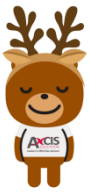	=	2
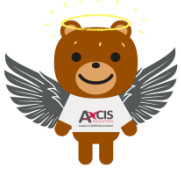	-	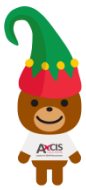	=	4
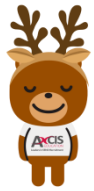	+	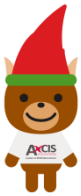	=	5

Now see if you can solve these trickier puzzles

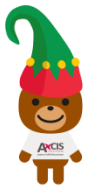	X	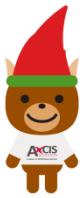	=	
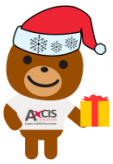	÷	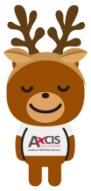	=	
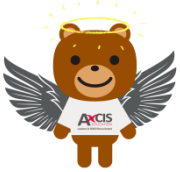	X	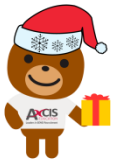	=	
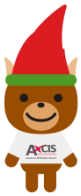	X	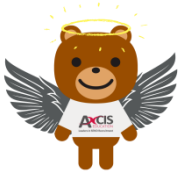	=	
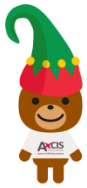	÷	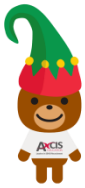	=	

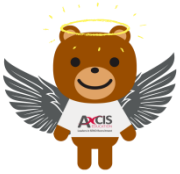	X	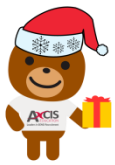	÷	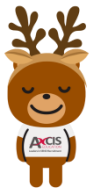	=	
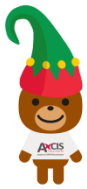	X	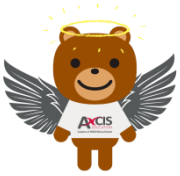	-	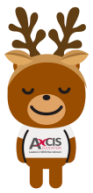	=	

Further worksheets available here:https://www.axcis.co.uk/candidates/useful-downloads-and-links/
Need answer sheets? Contact Axcis on: info@axcis.co.uk